Osserva le addizioni e disegna le palline-unità e scrivi il risultato.

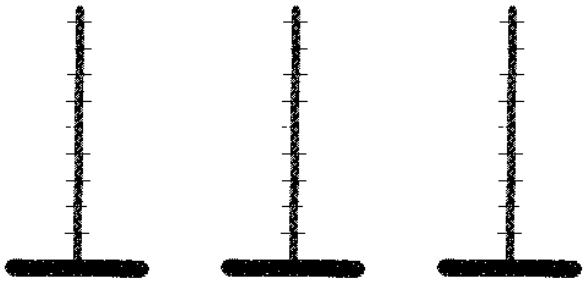

3 + 4 =

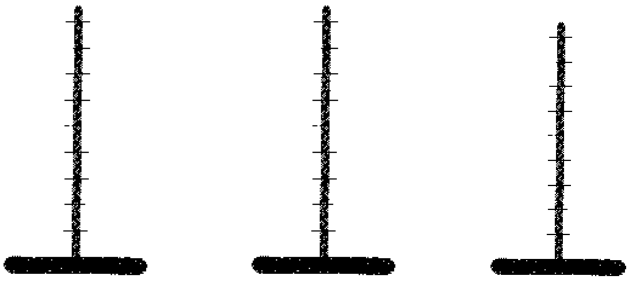

7 + 1 = _____

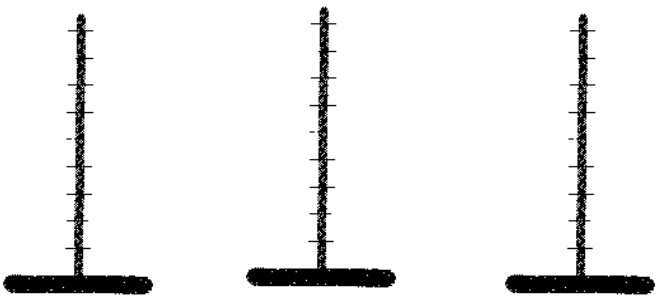

0 + 6 = _____

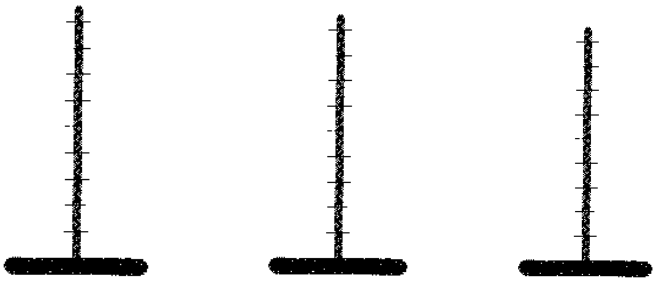

4 + 4 = _____